Matematik Tahun 2
Membandingkan Nilai Dua Nombor

Nama:_____ **Kelas:**_____

Arahan: Bandingkan nilai dua nombor berikut dengan simbol > < atau =

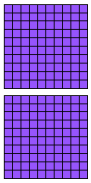	>	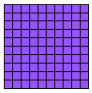	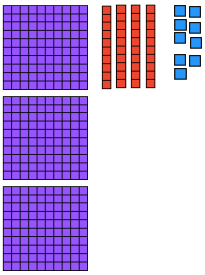		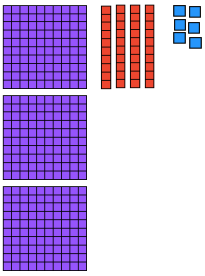
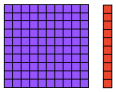		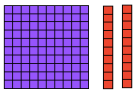	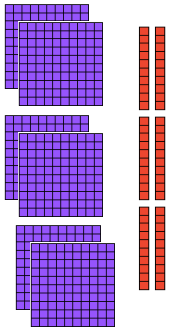		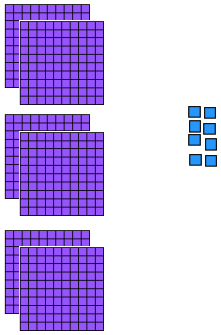
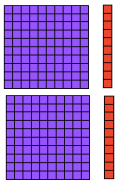		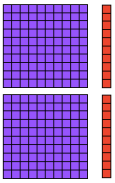	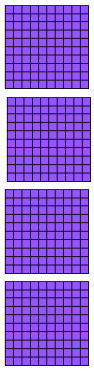		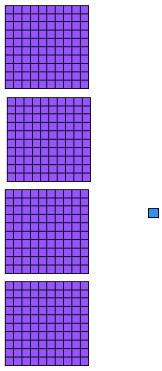
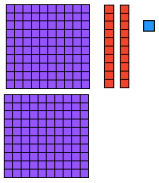		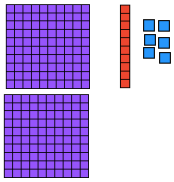	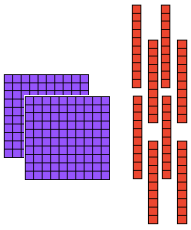		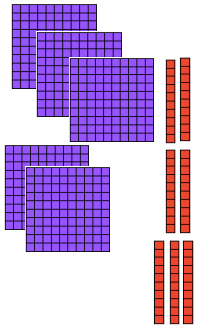